MATHE.NET Datum: _____ Name: _____

1 **Zeigt die Abbildung ein Würfelnetz?**

a)

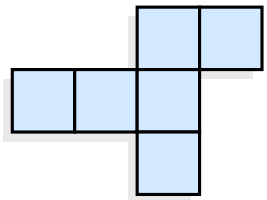

○ Ja ○ Nein

b)

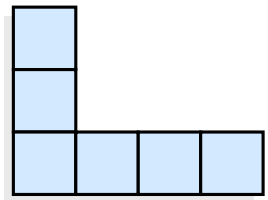

○ Ja ○ Nein

c)

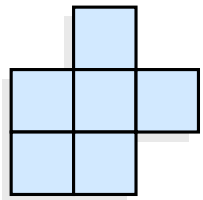

○ Ja ○ Nein

d)

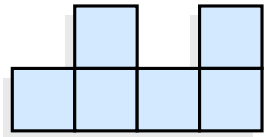

○ Ja ○ Nein

e)

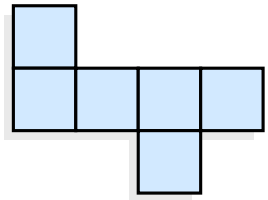

○ Ja ○ Nein

f)

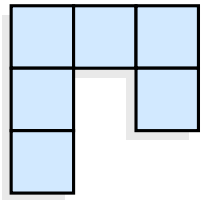

○ Ja ○ Nein

2 **Zeigt die Abbildung ein Würfelnetz?**

a)

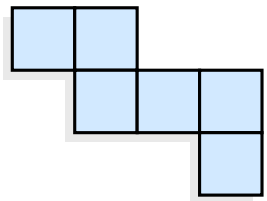

○ Ja ○ Nein

b)

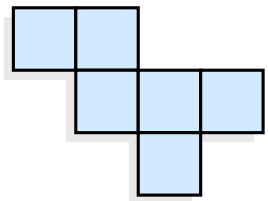

○ Ja ○ Nein

c)

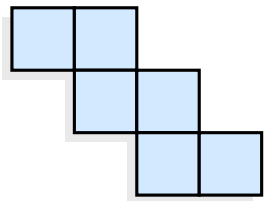

○ Ja ○ Nein

d)

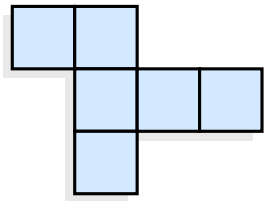

○ Ja ○ Nein

e)

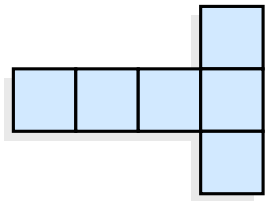

○ Ja ○ Nein

f)

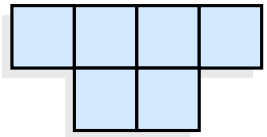

○ Ja ○ Nein

g)

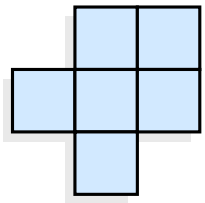

○ Ja ○ Nein

h)

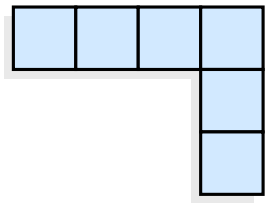

○ Ja ○ Nein

i)

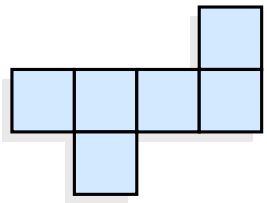

○ Ja ○ Nein

1 Zeigt die Abbildung ein Würfelnetz?

a) 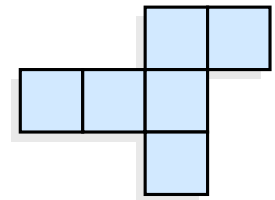

☒ Ja ○ Nein

b) 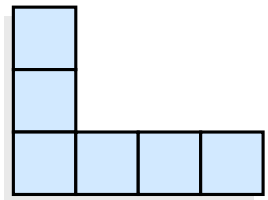

○ Ja ☒ Nein

c) 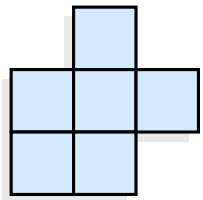

○ Ja ☒ Nein

d) 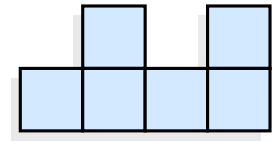

○ Ja ☒ Nein

e) 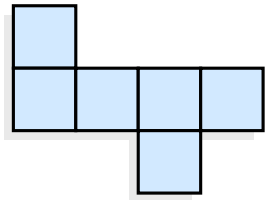

☒ Ja ○ Nein

f) 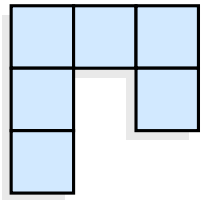

○ Ja ☒ Nein

2 Zeigt die Abbildung ein Würfelnetz?

a) 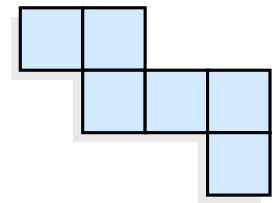

☒ Ja ○ Nein

b) 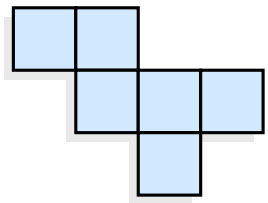

☒ Ja ○ Nein

c) 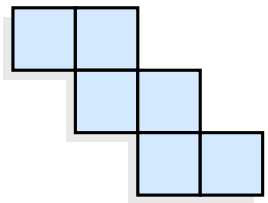

☒ Ja ○ Nein

d) 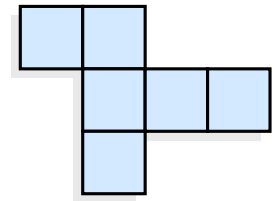

☒ Ja ○ Nein

e) 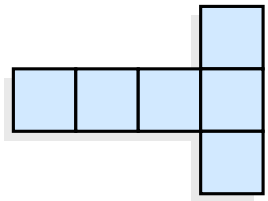

☒ Ja ○ Nein

f) 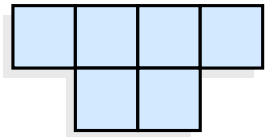

○ Ja ☒ Nein

g) 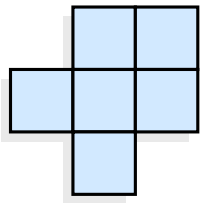

○ Ja ☒ Nein

h) 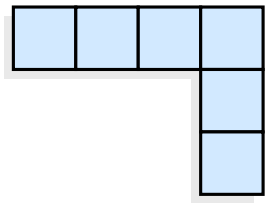

○ Ja ☒ Nein

i) 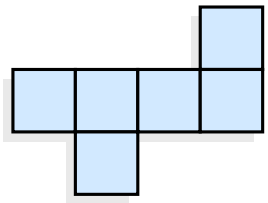

☒ Ja ○ Nein